Warm up:

Find the slope of the line through the given points.

1) (9, 5) and (2, -8)

$$\frac{\Delta y}{\Delta x} = \frac{-8-5}{2-9} = \frac{-13}{-7} = \frac{13}{7}$$

2) (-1, -5) and (4, 2)

$$\frac{2-(-5)}{4-(-1)} = \frac{7}{5}$$

HW Solutions

Find the slopes of the following functions.

1) y = 3x + 1

x	3x+1	y
0	3(0)+1	1
1	3(1)+1	4

$\frac{4-1}{1-0} = \frac{3}{1} = 3$

2) y = -2x - 5

x	y
0	-5
1	-7

$\frac{-7-(-5)}{1-0} = \frac{-2}{1} = -2$

3) y = (2/3)x

x	y
0	0
3	2

$\frac{2-0}{3-0} = \frac{2}{3}$

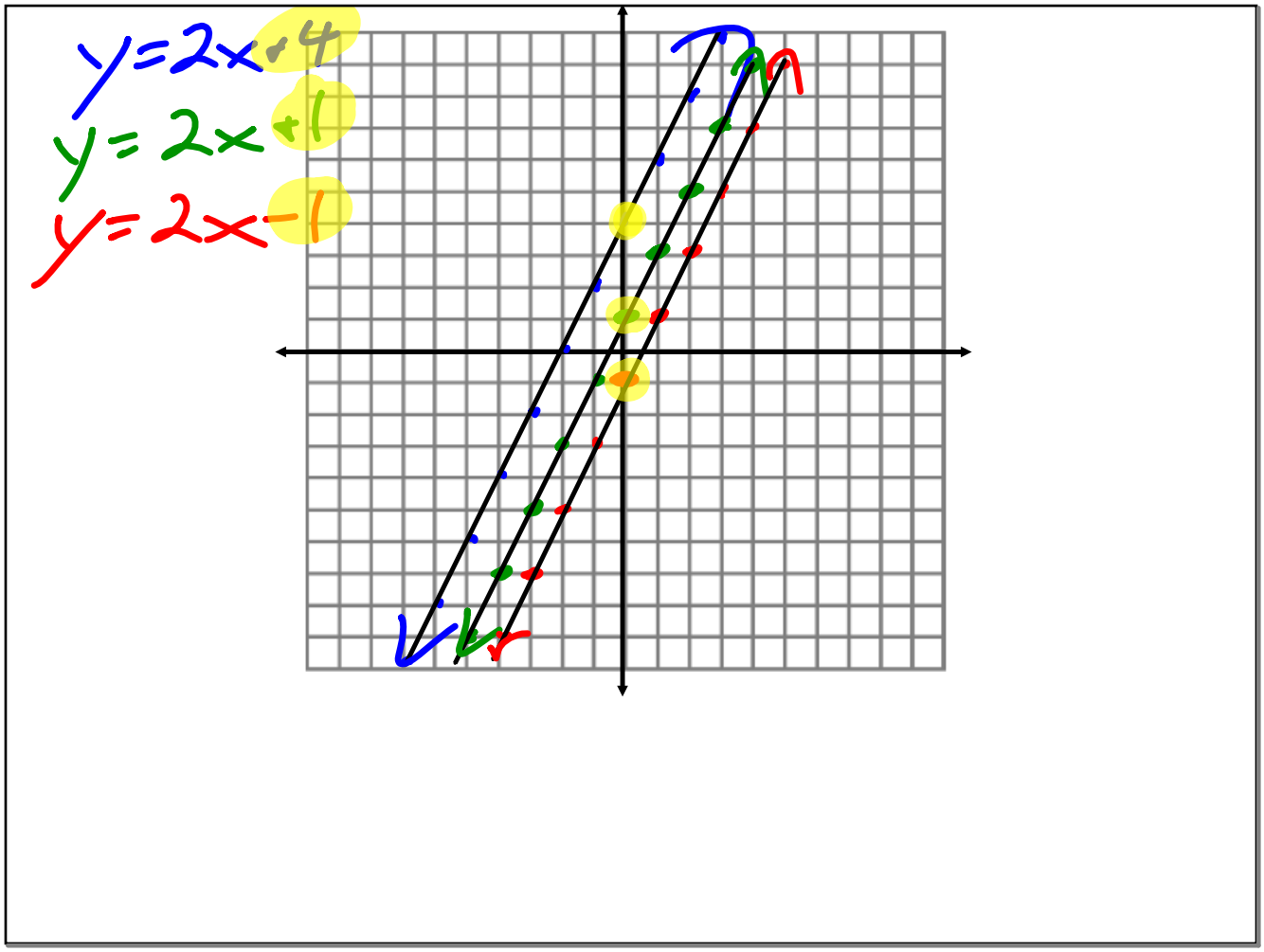

$y = 2x + 4$

$y = 2x + 1$

$y = 2x - 1$

y=2x+4
y=2x+1
y=2x-1

Slope-intercept Form

$$y = mx + b$$

m = slope

b = y-intercept
(the point at which the line intersects the y-axis)

January 10, 2022

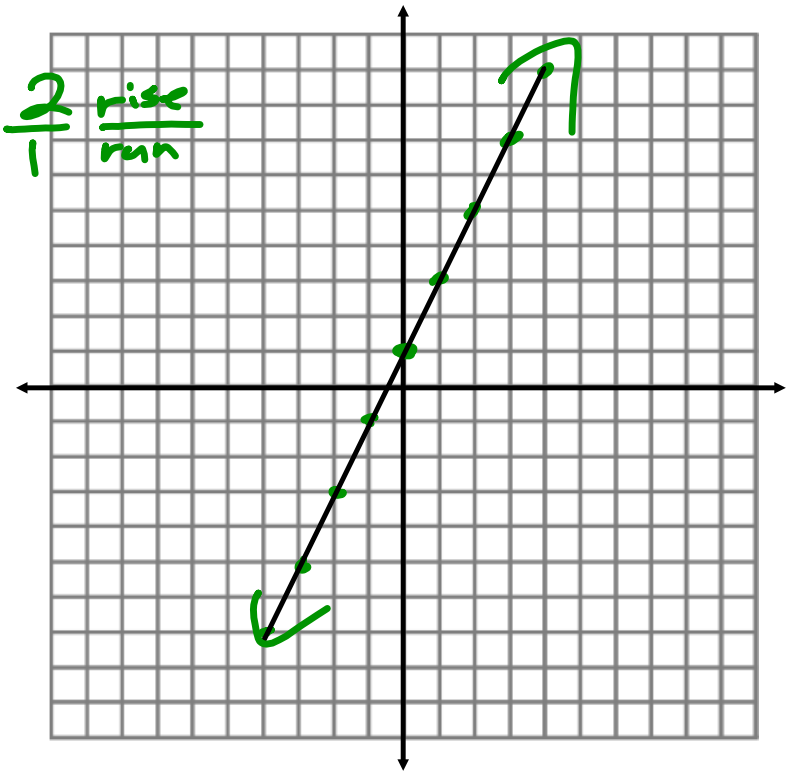

$y = 2x + 1$

slope = $2 = \frac{2}{1}$ $\frac{\text{rise}}{\text{run}}$

y-int = 1

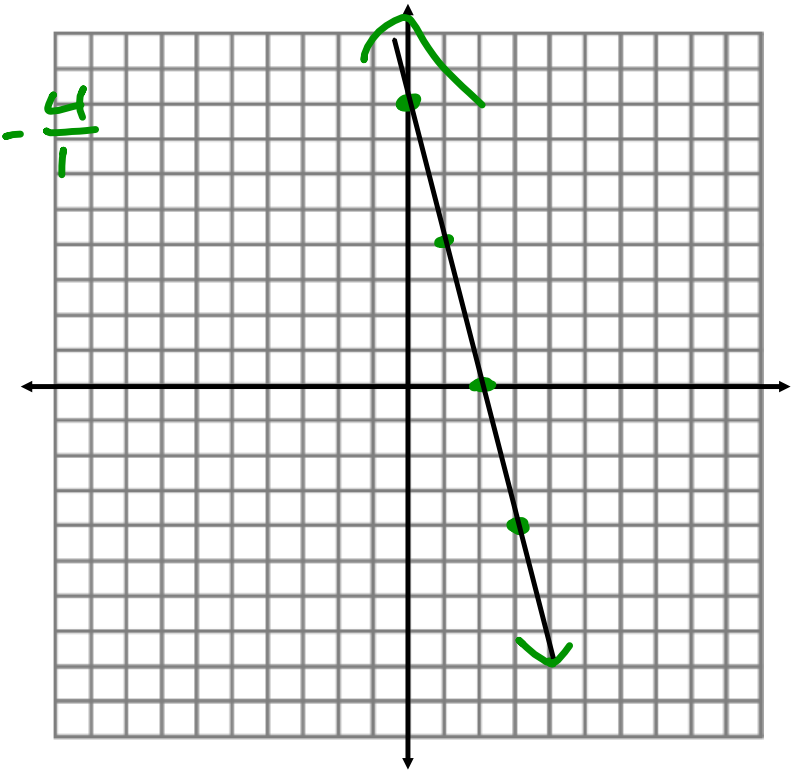

$y = -4x + 8$

slope $= -4 = -\frac{4}{1}$

y-int $= 8$

$y = x - 3$

$m = 1 = \frac{1}{1}$

$b = -3$

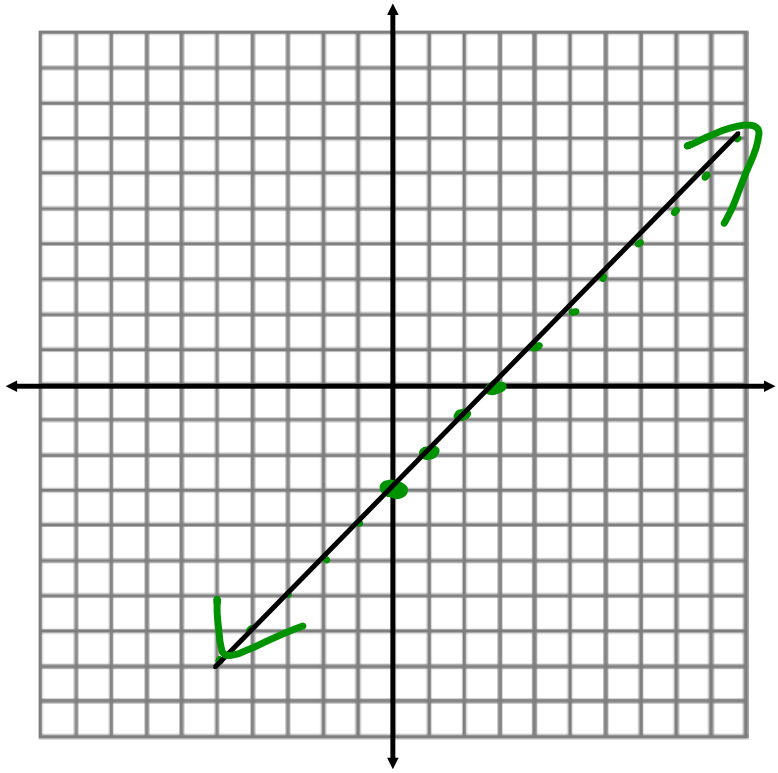

$y = (2/3)x - 5$

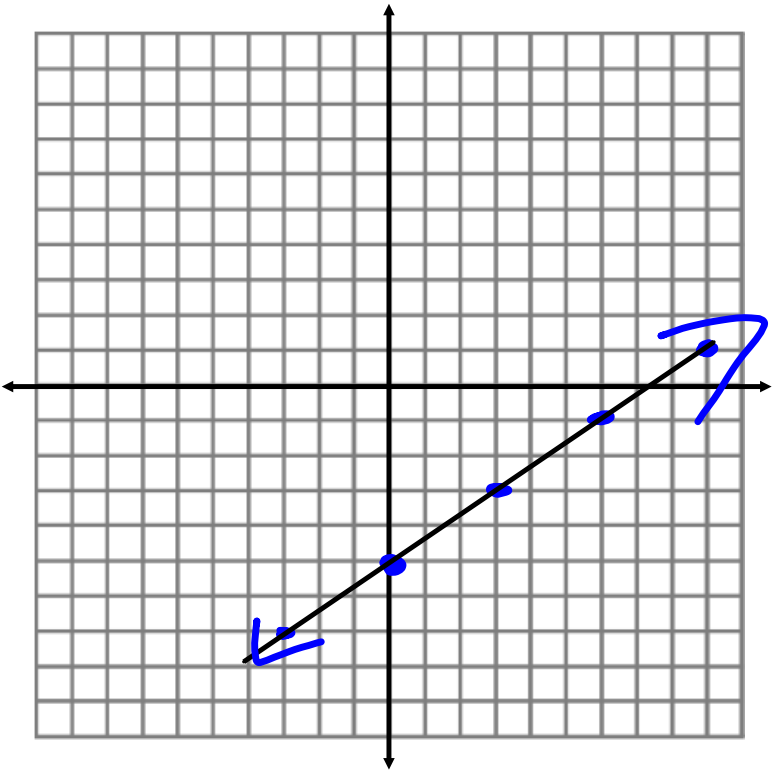

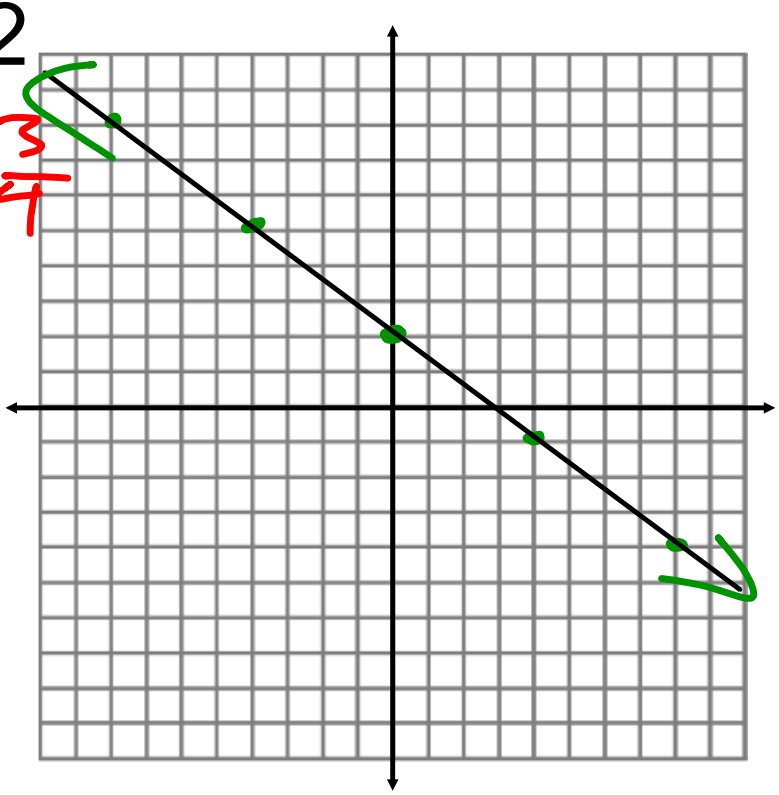

$y = -(3/4)x + 2$

$\frac{-3}{4} = \frac{3}{-4} = -\frac{3}{4}$

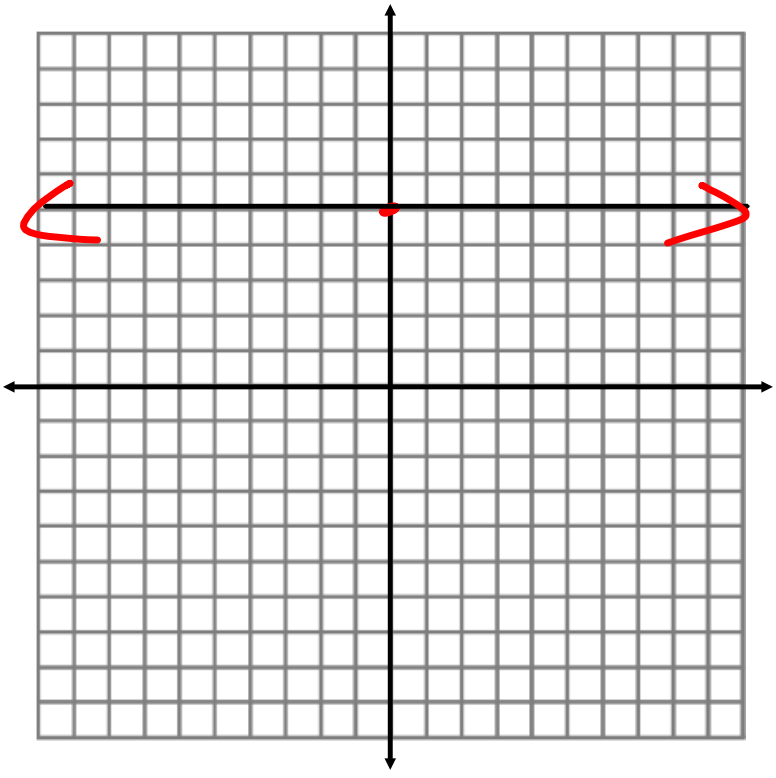

$y = 5$

$y = 0x + 5$